1 Combien de... ?

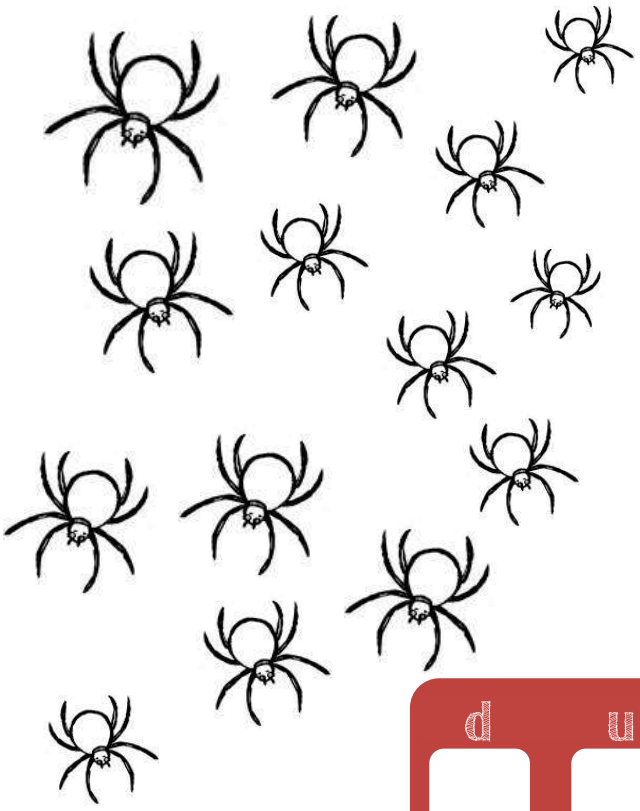

d	u

http://haddock.eklablog.com/

2 Combien de... ?

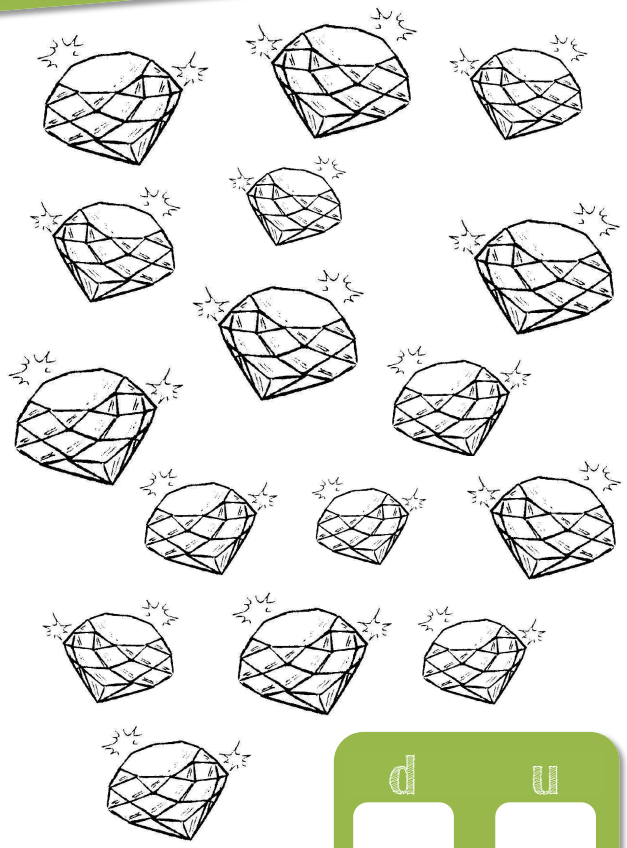

d	u

3 Combien de... ?

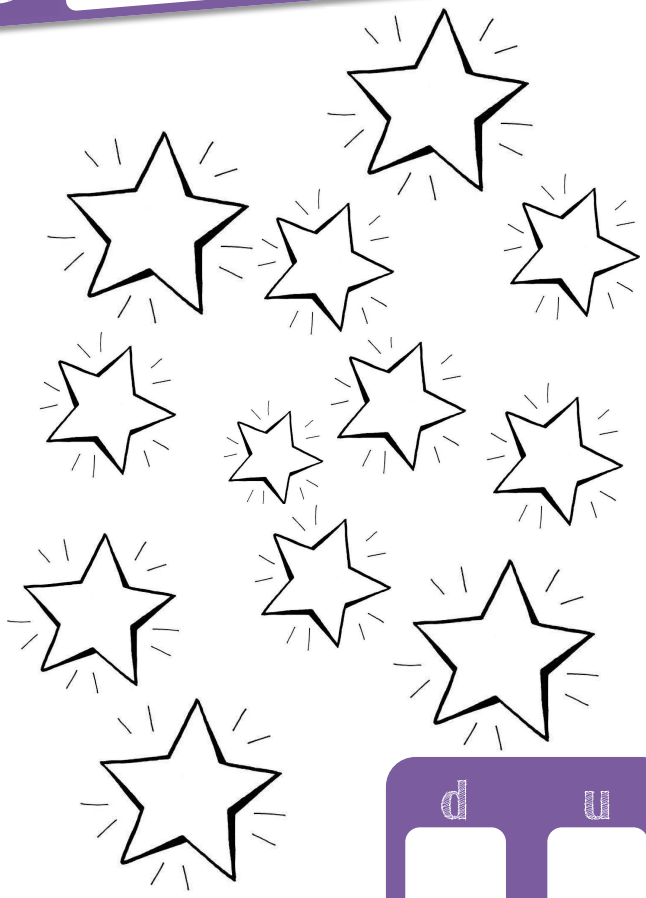

d	u

http://haddock.eklablog.com/

4 Combien de... ?

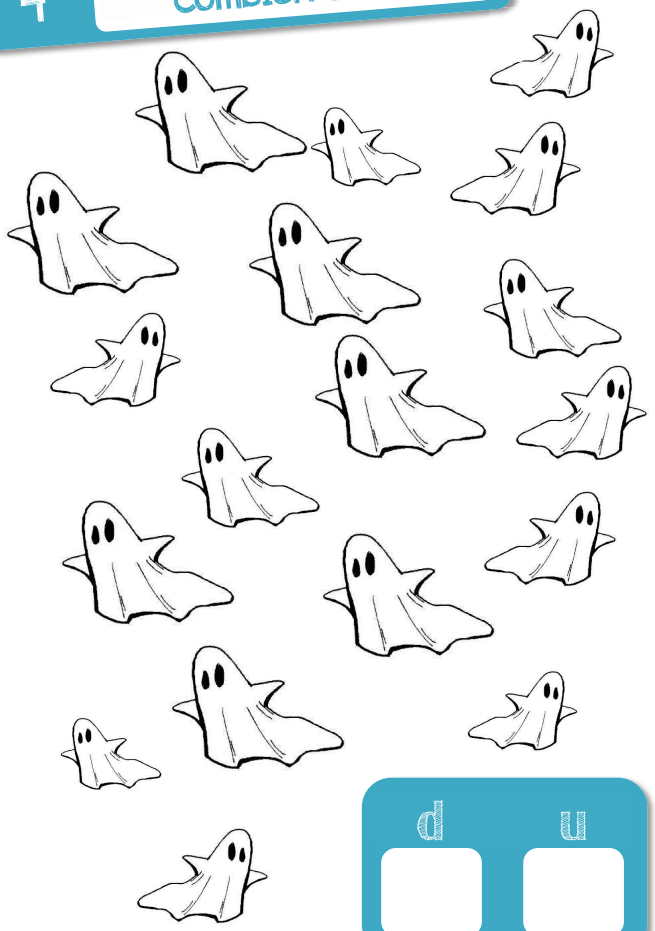

d	u

5 Combien de... ?

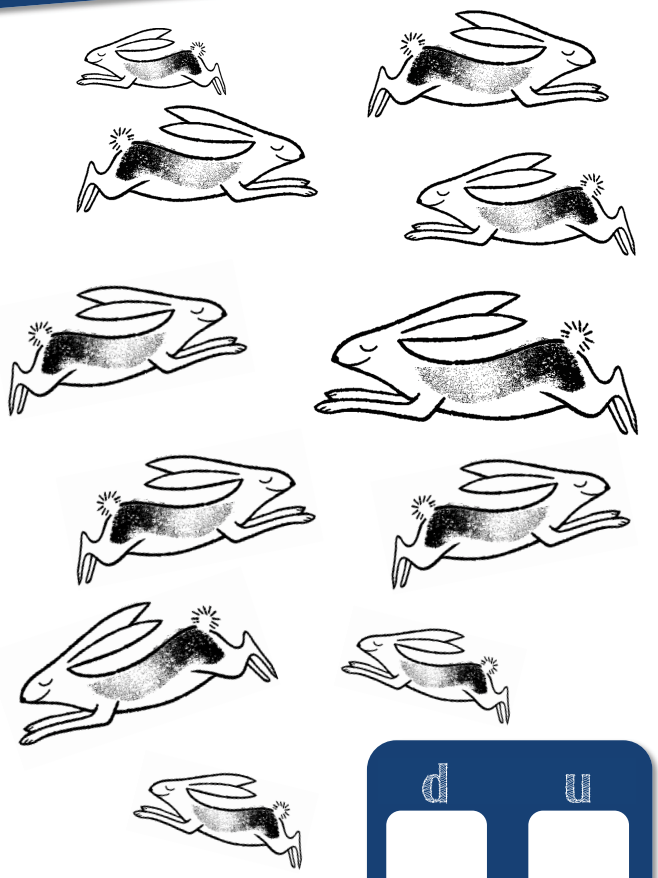

d	u

http://haddock.eklablog.com/

6 Combien de... ?

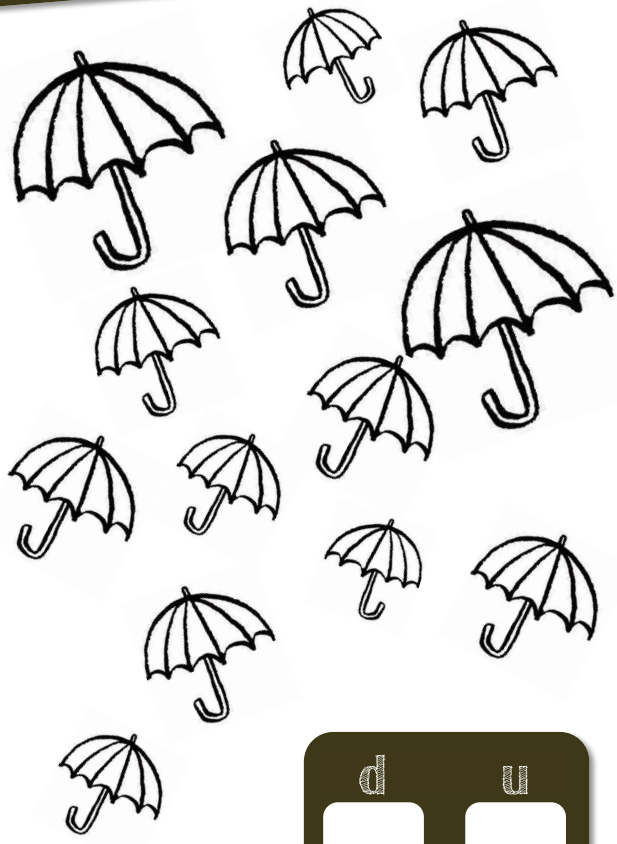

d	u

7 Combien de... ?

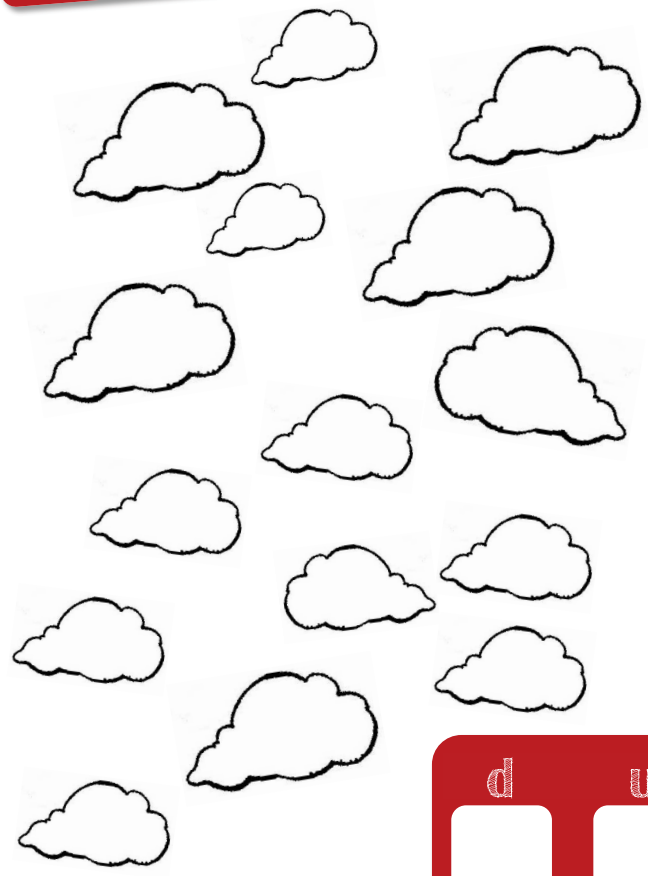

d	u

http://haddock.eklablog.com/

8 Combien de... ?

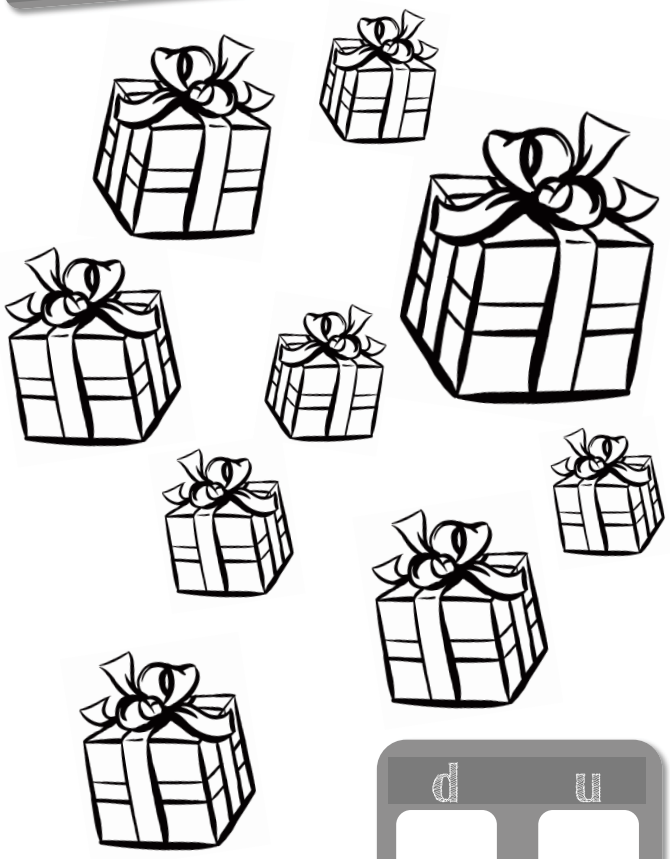

d	u