


9

Combien de... ?




d	u
<input type="text"/>	<input type="text"/>

<http://haddockeklablog.com/>

10


Combien de... ?



d	u
<input type="text"/>	<input type="text"/>

11

Combien de... ?




d	u
<input type="text"/>	<input type="text"/>

<http://haddockeklablog.com/>

12


Combien de... ?



d	u
<input type="text"/>	<input type="text"/>

13

Combien de... ?




A blue rectangular box with two white square slots. The left slot contains the letter 'd' and the right slot contains the letter 'u'.

<http://haddock.eklablog.com/>

14


Combien de... ?



A dark green rectangular box with two white square slots. The left slot contains the letter 'd' and the right slot contains the letter 'u'.

15

Combien de... ?



A red rectangular box with two white square slots. The left slot contains the letter 'd' and the right slot contains the letter 'u'.

<http://haddock.eklablog.com/>

16

Combien de... ?



A grey rectangular box with two white square slots. The left slot contains the letter 'd' and the right slot contains the letter 'u'.